レベル６
復習

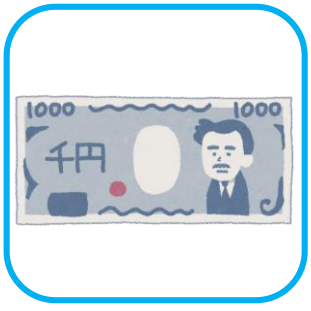

●

●
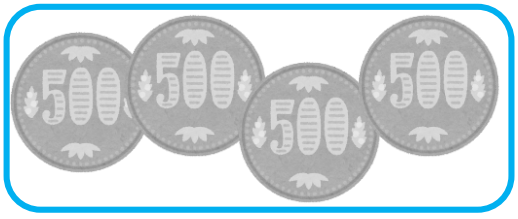

●
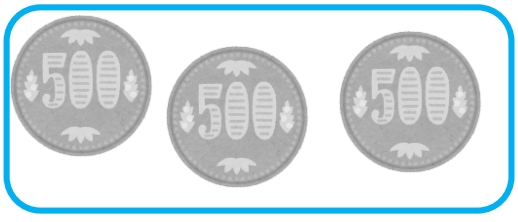

●
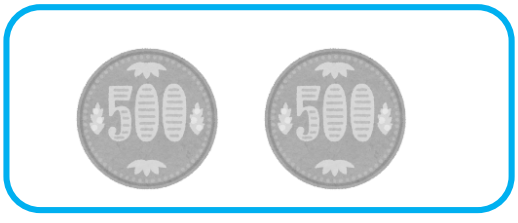

レベル６
復習

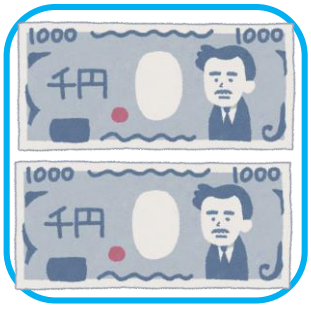

●

●
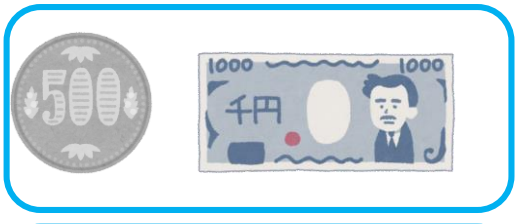

●
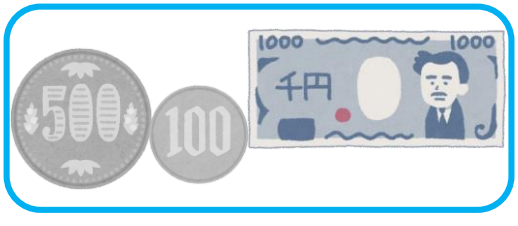

●
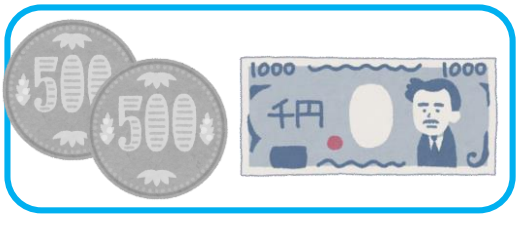

レベル７

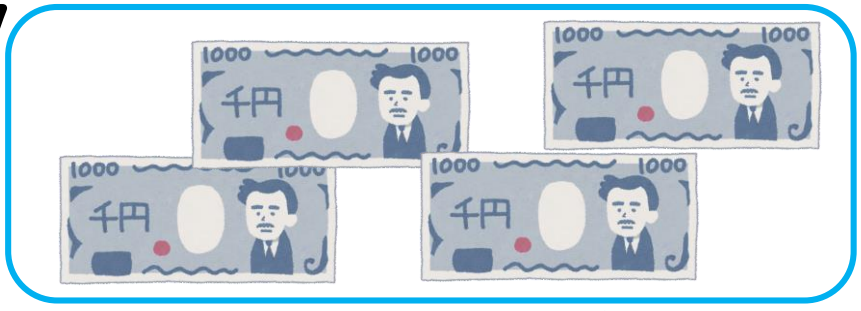

1000円 が５まい

□円 × □まい ＝ □円

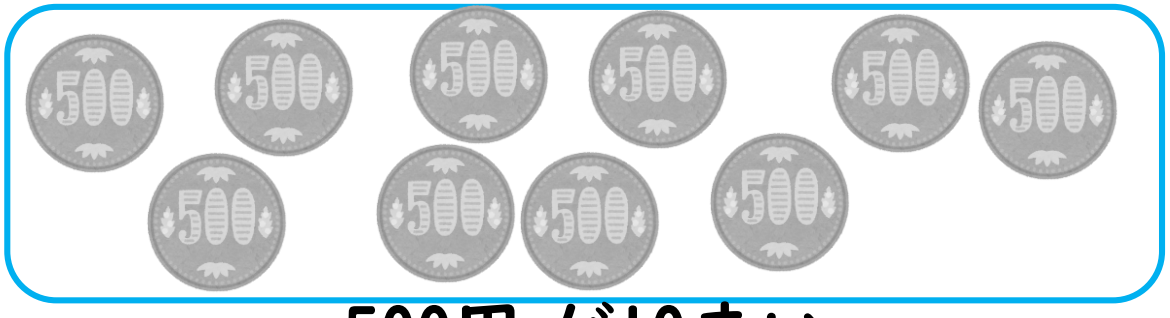

500円 が10まい

□円 × □まい ＝ □円

問題

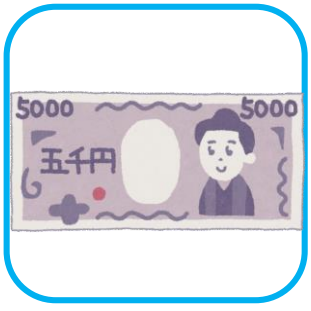
5000
5000
五千円

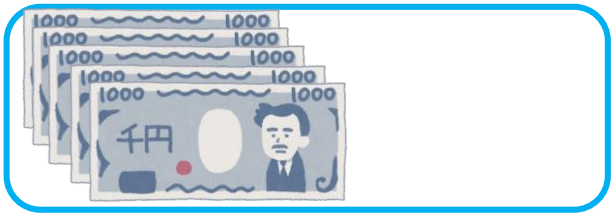

●

1000
千円

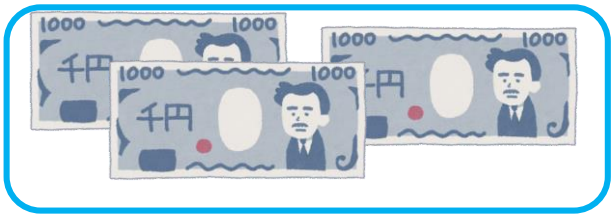

●

1000
千円

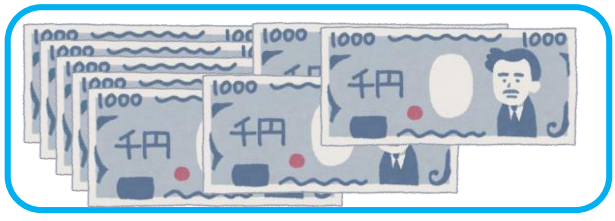

●

1000
千円

問題

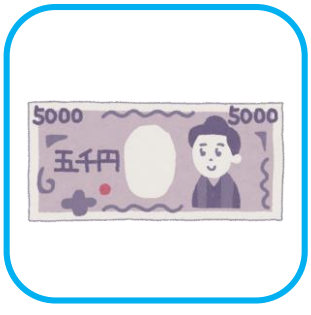
5000
5000
五千円

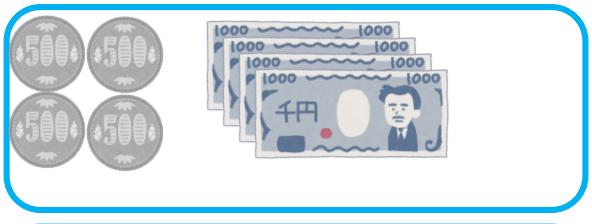

●

500
1000
千円

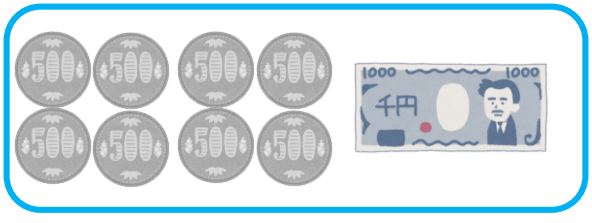

●

500
1000
千円

●

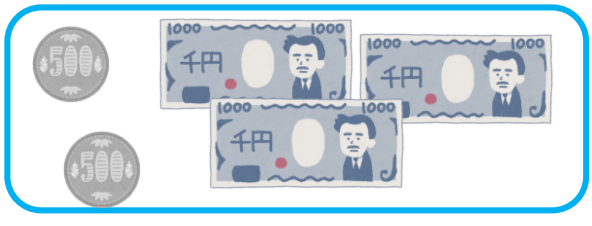
500
1000
千円

問題

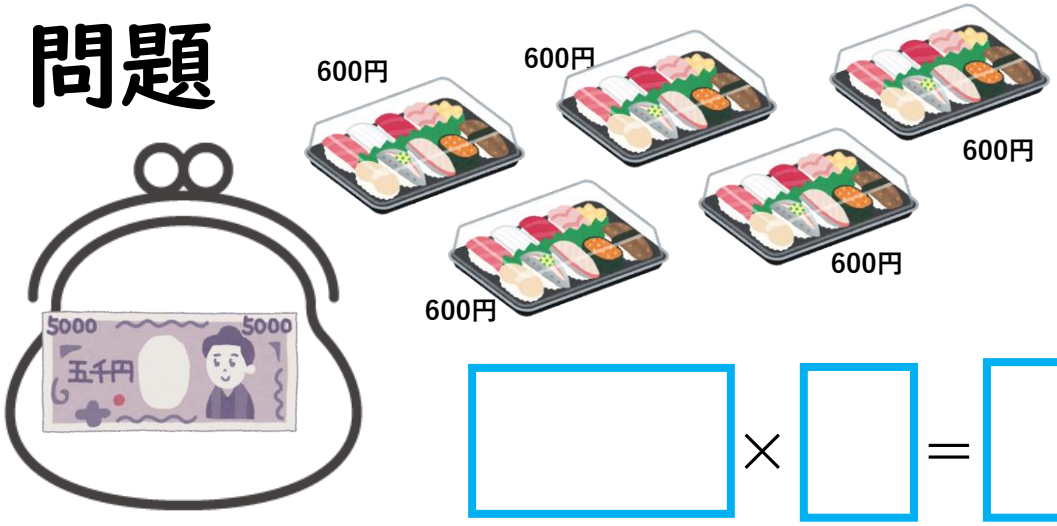
600円
600円
600円
600円
600円
5000
5000
五千円

□ × □ ＝ □

おつり □ － □ ＝ □

問題

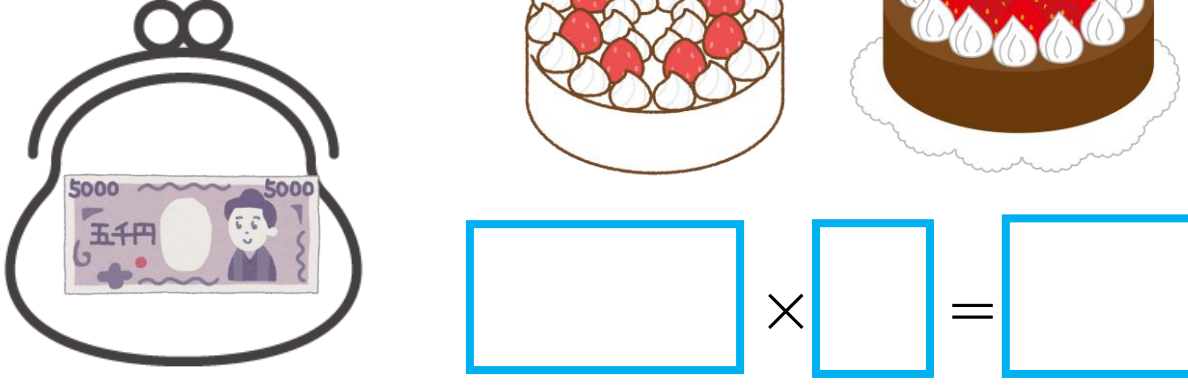
2300円
2300円
5000
5000
五千円

□ × □ ＝ □

おつり □ － □ ＝ □